The Piano Keyboard

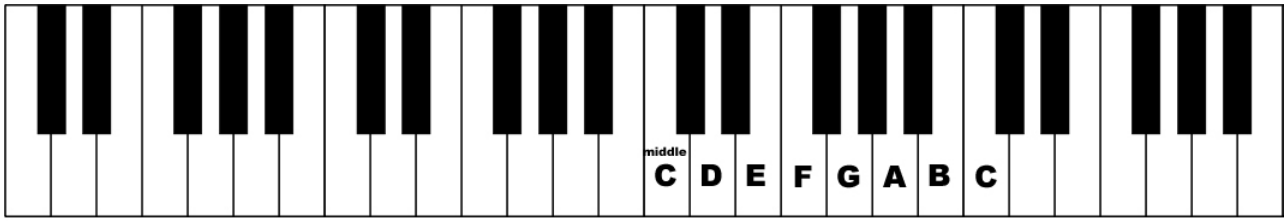

Label the rest of the white keys on this piano keyboard:

What note is always to the left of the two black keys? _____

What note is always to the right of the three black keys? _____

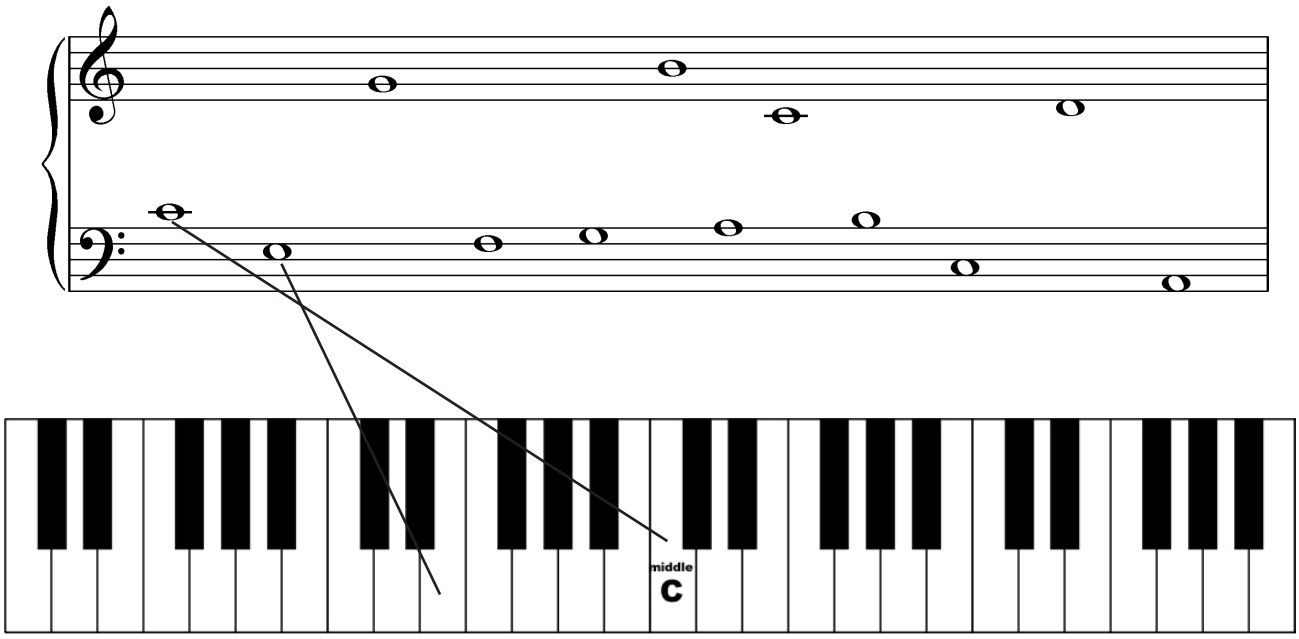

Match up these notes on the grand stave to the keyboard below:

Colour the following keys on the piano keyboard:

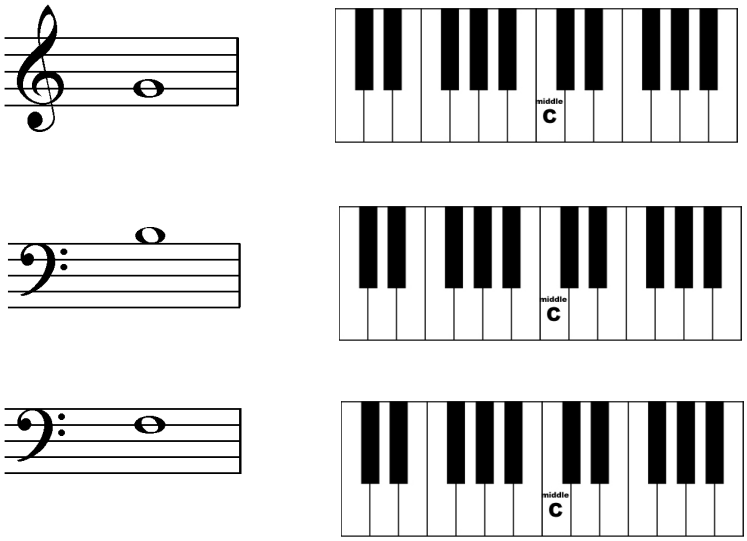

Reproducible if current license for this product is owned at funmusicco.com
© 2010 The Fun Music Company Pty Ltd